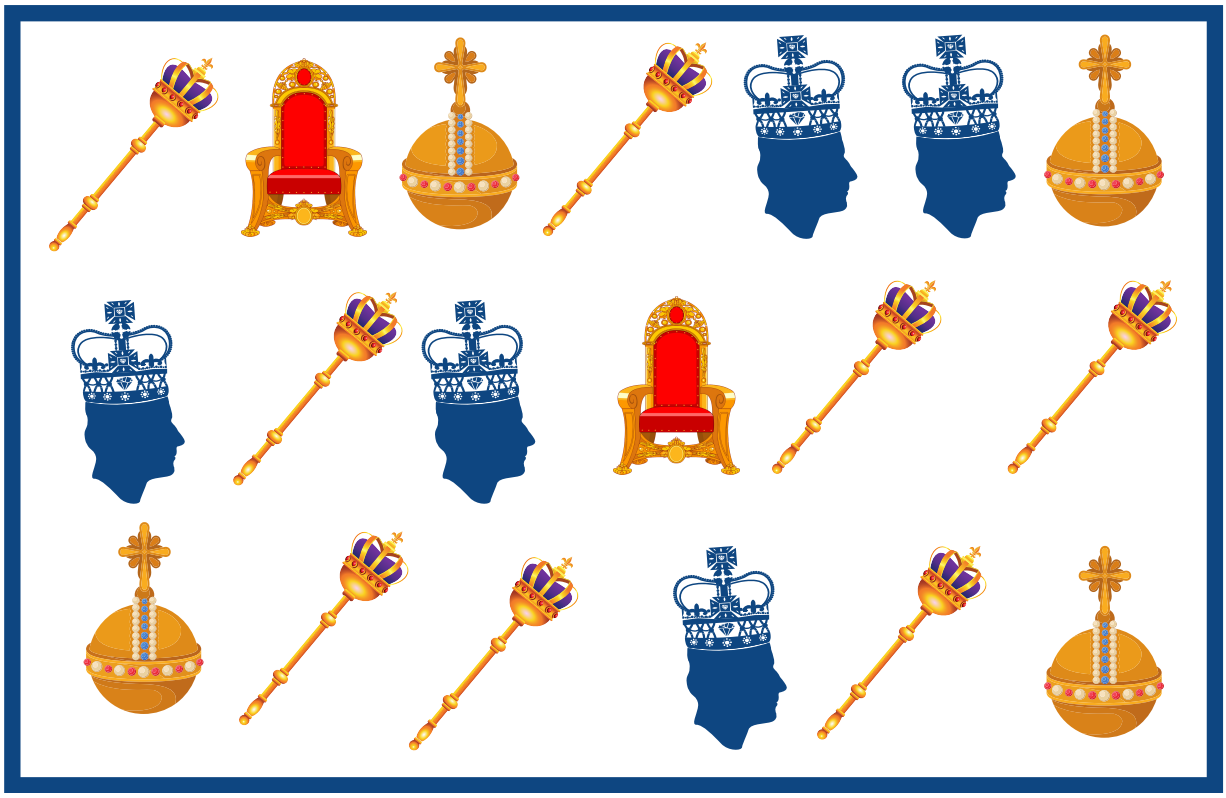

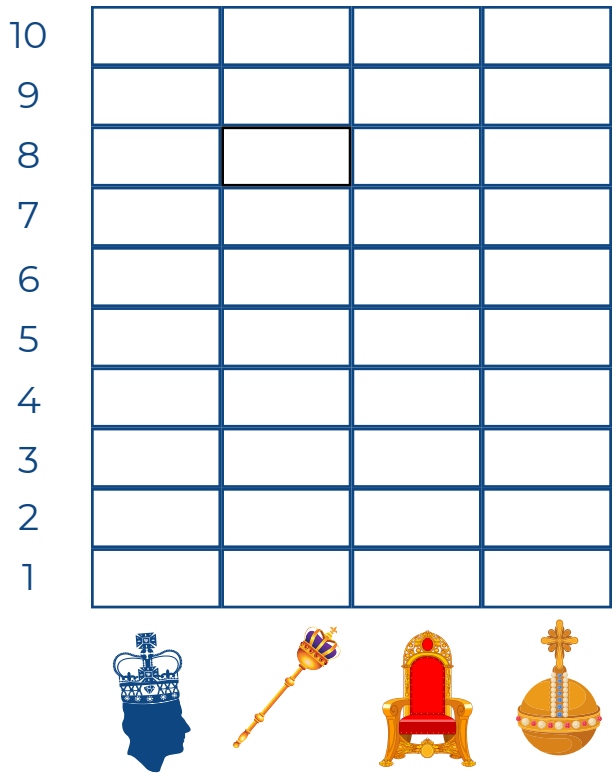

Find and graph the items listed. Then answer the questions below.

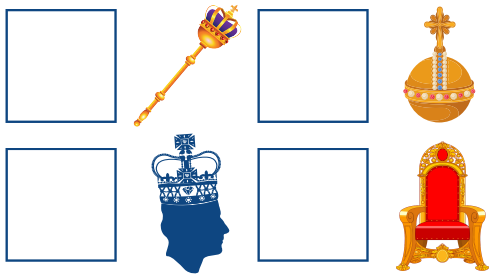

How many of each?

Which item did you find the most of?

_____

Which item did you find the least of?

_____

KING CHARLES III CORONATION

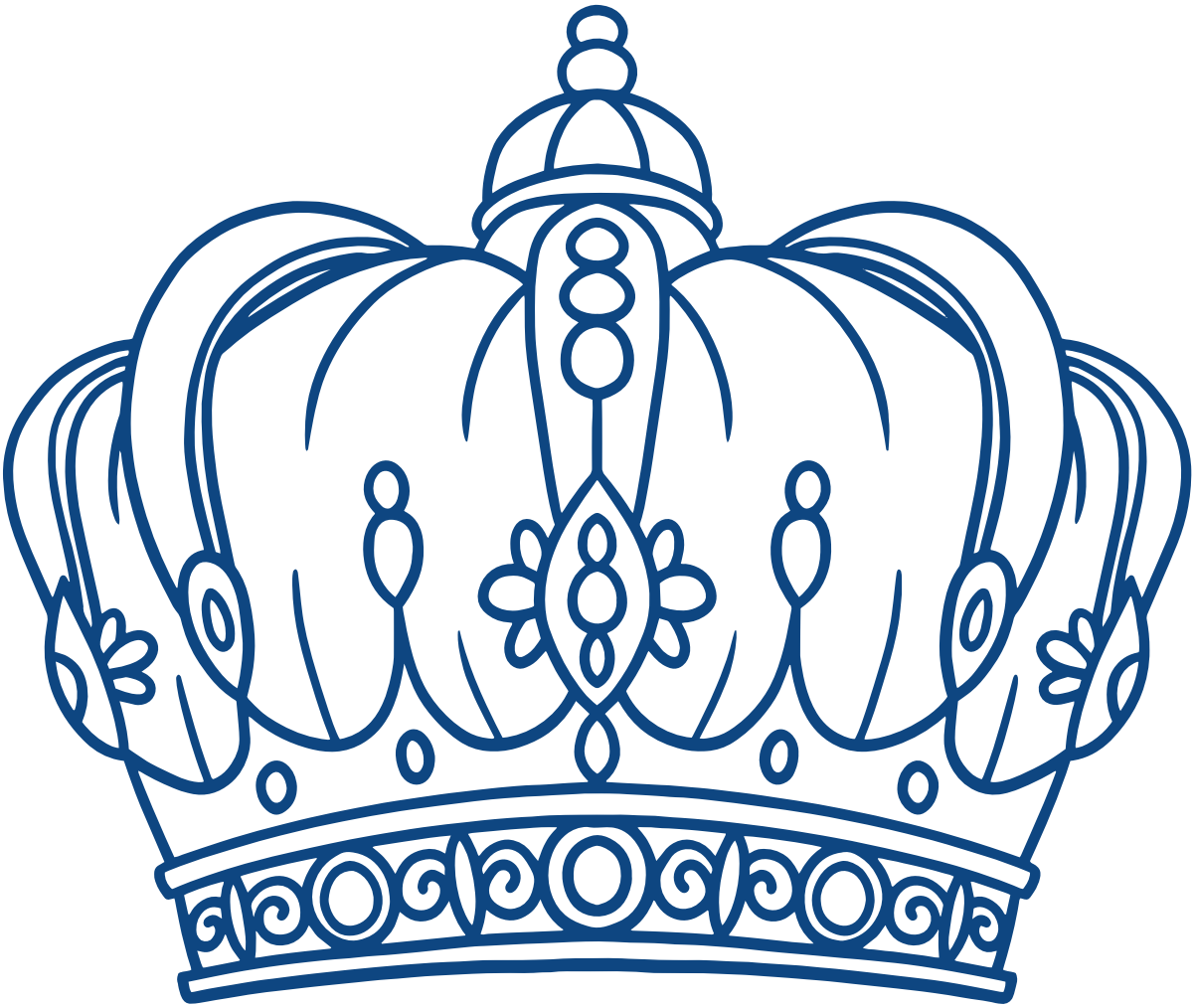

KING CHARLES III CORONATION

How many Sovereign's Sceptres and Orbs can you find?

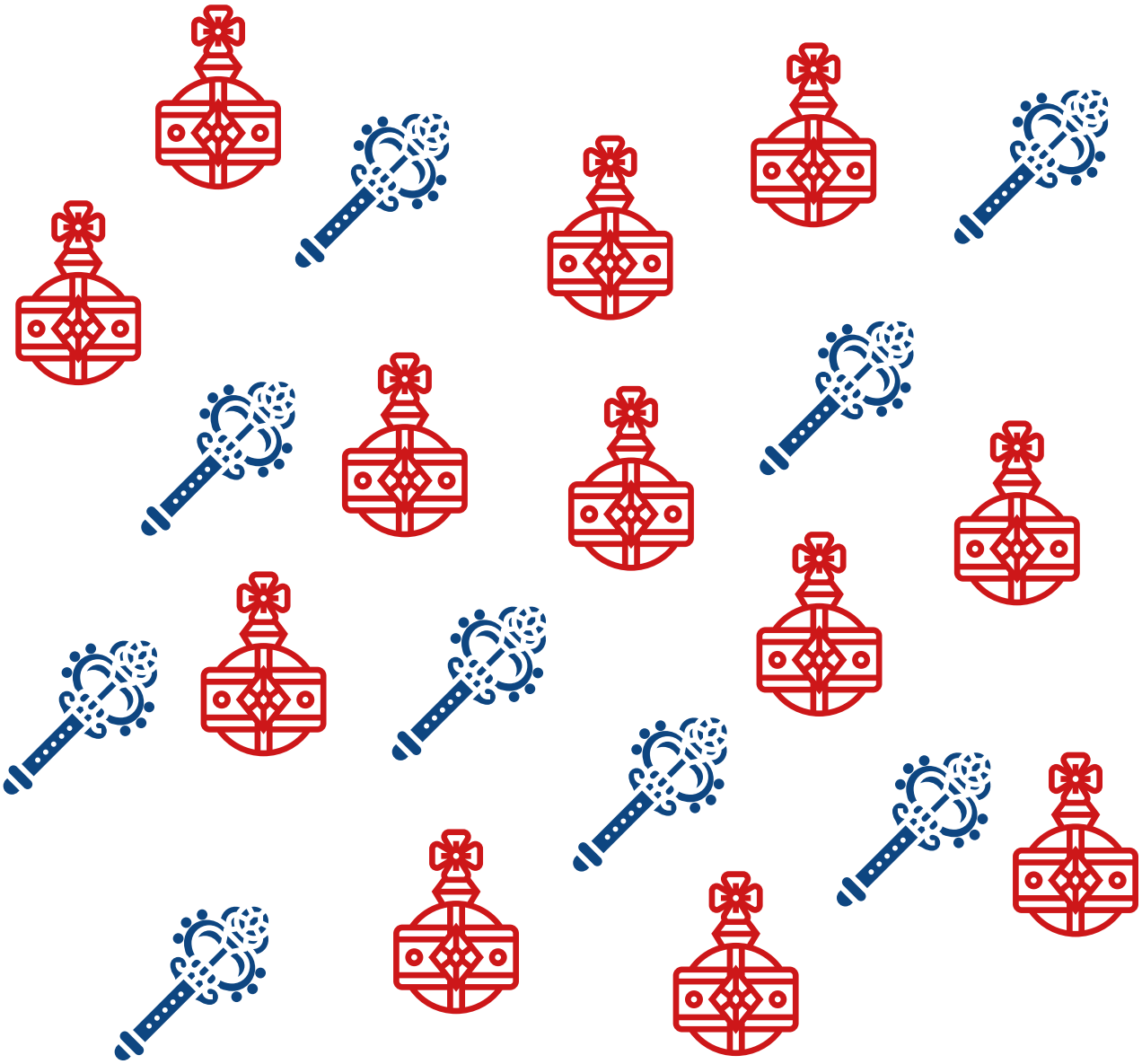

KING CHARLES III CORONATION

Can you find the King?

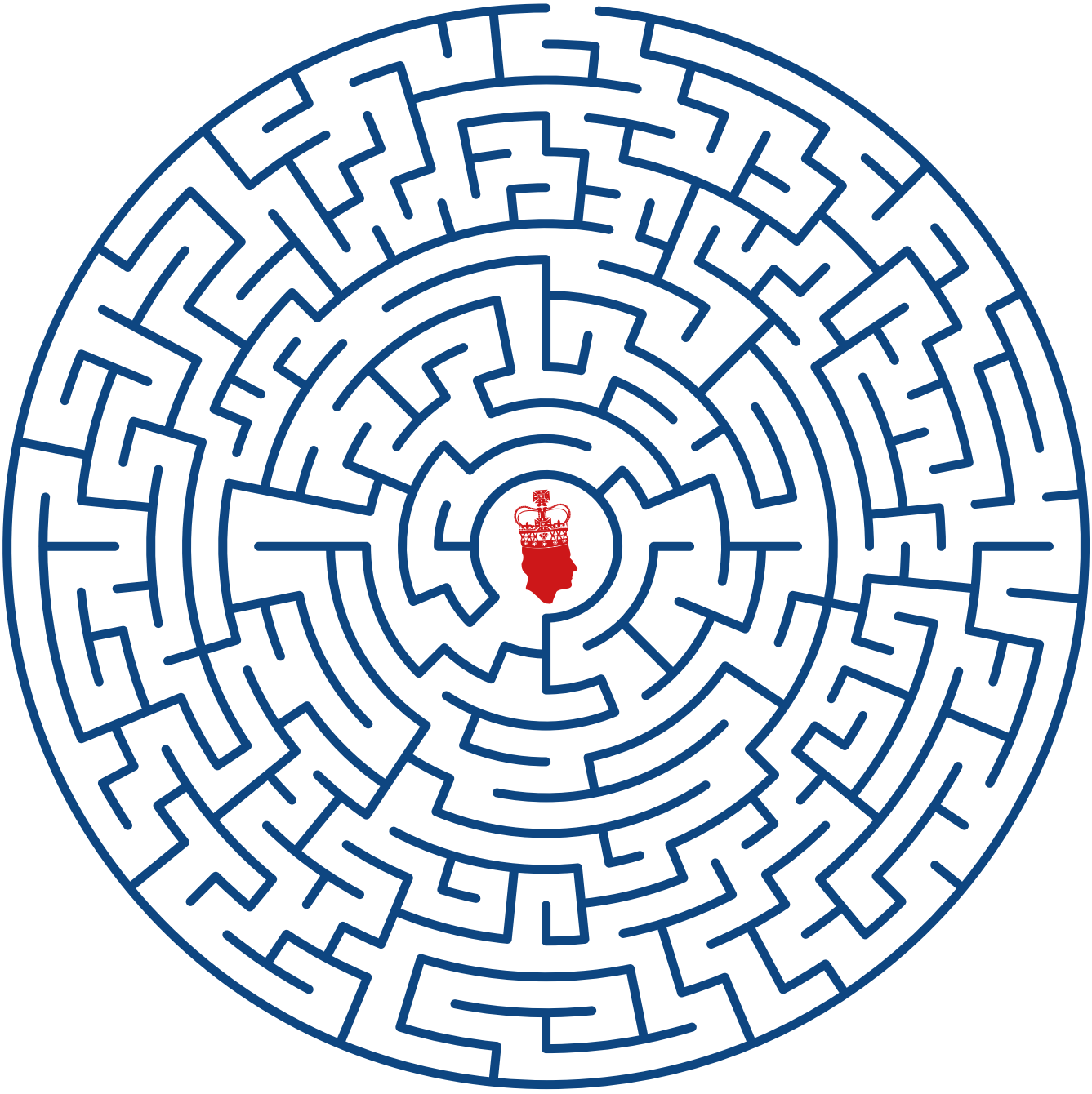